**Lesson 5,6 Heat - Worksheet**

**I CHOOSE THE BEST ANSWER**

**1-** Name the device which is used to measure the hotness or coldness of an object.
**(a)** Pico meter
**(b)** Barometer
**(c)** Manometer
**(d)** Thermometer

**2-** Which one is filled in the bulb of a thermometer?
**(a)** Mercury
**(b)** Lead
**(c)** Copper
**(d)** Silver

**3-** Heat always flows
**(a)** from a colder object to a hotter object
**(b)** from a hotter object to a colder object
**(c)** in both the directions
**(d)** heat never flows from one object to other

**4-** Conduction is the method of transfer of heat in
**(a)** liquids
**(b)** solids
**(c)** gases
**(d)** vacuum

**5-** Heat from the sun reaches to the earth by
**(a)** radiation
**(b)** conduction
**(c)** convection
**(d)** all of these

**6-** Paheli and Boojho measured their body temperature. Paheli found her's to be 98.6°F and Boojho recorded 37°C. Which of the following statement is true?
**(a)** Paheli has a higher body temperature than Boojho.
**(b)** Paheli has a lower body temperature than Boojho.
**(c)** Both have normal body temperature.
**(d)** Both are suffering from fever.

**7-**

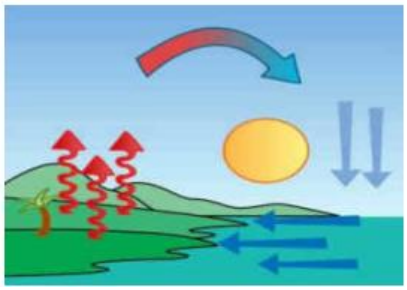

Examine the image and Identify the phenomenon –
**(a)**Conduction
(b)Land breeze
(c)Sea breeze
(d)Both b and c

**8-**

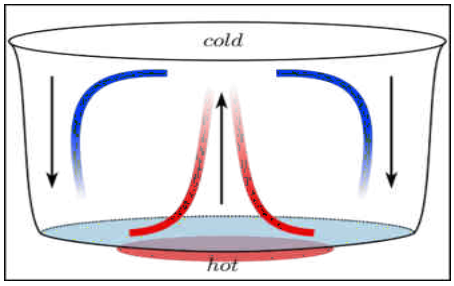

Examine the image and Identify the phenomenon which is occurring inside the pot-

**(a)** Convection
**(b)** Conduction
**(c)** Heating
**(d)** Evaporation

**9.** A marble tile would feel cold as compared to a wooden tile on a winter morning because the marble tile

**(a)** is a better conductor of heat than the wooden tile.

**(b)** is polished while the wooden tile is not polished.

**(c)** reflects more heat than wooden tile.

**(d)** is a poor conductor of heat than the wooden tile.

**10.** A beggar wrapped himself with a few layers of newspaper on a cold winter night. This helped him to keep himself warm because

**(a)** friction between the layers of newspaper produces heat.

**(b)** air trapped between the layers of newspaper is a bad conductor of heat.

**(c)** newspaper is a conductor of heat.

**(d)** newspaper is at a higher temperature than the temperature of the surrounding.

**11.**

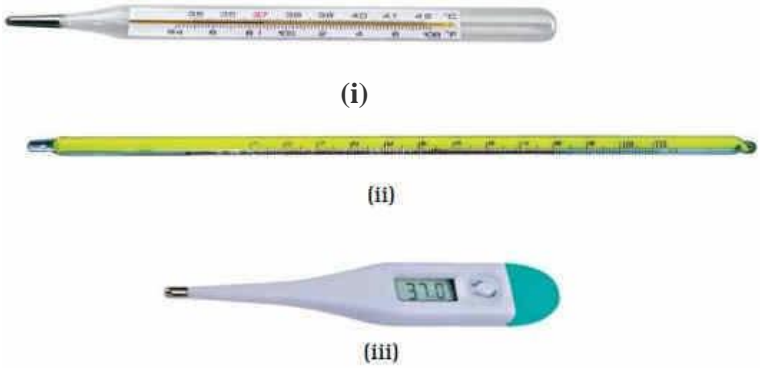

Boojho has three thermometers as shown in Figure 4.1. He wants to measure the temperature of his body and that of boiling water. Which thermometer (s) should he choose?

**(a)** Thermometer (i) or (iii) for measuring body temperature and (ii) for measuring the temperature of boiling water.

**(b)** Thermometer (i) for measuring the temperature of both.

**(c)** Thermometer (ii) for measuring the temperature of both.

**(d)** Thermometer (iii) for measuring the temperature of both.